# Stage 6 PROMPT sheet

## 6/1 Place value in numbers to 10million

The position of the digit gives its size

| Ten millions | Millions | Hundred thousands | Ten thousands | thousands | hundreds | tens | units |
|---|---|---|---|---|---|---|---|
| 1 | 2 | 3 | 4 | 5 | 6 | 7 | 8 |

Example

The value of the digit '1' is 10 000 000
The value of the digit '2' is 2 000 000
The value of the digit '3' is 300 000
The value of the digit '4' is 40 000

## 6/1 Round whole numbers

**Example** 1– Round 342 679 to the nearest 10 000

- Step 1 – Find the 'round-off digit' - 4
- Step 2 – Move one digit to the right - 2

4 or less? YES – leave 'round off digit' unchanged
- Replace following digits with zeros

ANSWER – 340 000

**Example** 2– Round 345 679 to the nearest 10 000

- Step 1 – Find the 'round-off digit' - 4
- Step 2 – Move one digit to the right - 5

5 or more? YES – add one to 'round off digit'
- Replace following digits with zeros

ANSWER – 350 000

## 6/2 Negative numbers

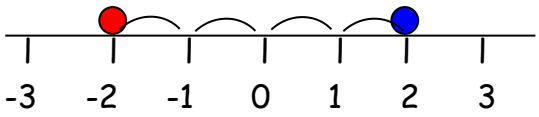


2 > -2 → We say 2 is bigger than -2

-2 < 2 → We say -2 is less than 2

The difference between 2 and -2 = 4 (see line)

Remember the rules:

- When subtracting go down the number line
- When adding go up the number line

- 8 + - 2 is the same as 8 – 2 = 6
- 8 - + 2 is the same as 8 – 2 = 6
- 8 - - 2 is the same as 8 + 2 = 10

## 6/3 Multiply numbers & estimate to check

e.g. 152 x 34

COLUMN METHOD

```
  152
   34x
  608   (x4)
 4560   (x30)
 5168
```

## 6/3 Use estimates to check calculations

152 x 34
≈150 x 30
≈4500

≈ is the symbol for 'roughly equals'

## 6/3 Divide numbers & estimate to check

With a remainder also expressed as a fraction

e.g. 4928 ÷ 32

BUS SHELTER METHOD

```
      0 2 8
   15)4 3 2
     -3 0↓
      1 3 2
     -1 2 0
        1 2
```

```
      0 2  8  r 12
   15)4⁴3¹³2
```

ANSWER - 432 ÷ 15 = **28 r 12**

$= \mathbf{28}\frac{12}{15}$

## 6/3 continued

**With a remainder expressed as a decimal**

```
      0 2 8 . 8
15 ) 4 3 2 . 0
     -3 0 ↓
       1 3 2
      -1 2 0
         1 2
```

```
      0 2  8 . 8
15 ) 4⁴3¹³2 .¹²0
```

ANSWER - 432 ÷ 15 = **28 . 8**

## 6/3 Use estimates to check calculations

432 ÷ 15

≈ 450 ÷ 15

≈ 30

## 6/4 Factors, multiples & primes

- **FACTORS** are what divides exactly into a number

e.g. Factors of 12 are:

| | |
|---|---|
| 1 | 12 |
| 2 | 6 |
| 3 | 4 |

Factors of 18 are:

| | |
|---|---|
| 1 | 18 |
| 2 | 9 |
| 3 | 6 |

The common factors of 12 & 18 are: 1, 2, 3, 6,

The Highest Common Factor is: 6

- **PRIME NUMBERS** have only TWO factors

e.g. Factors of 7 are:

| | |
|---|---|
| 1 | 7 |

Factors of 13 are

| | |
|---|---|
| 1 | 13 |

So 7 and 13 are both prime numbers

- **MULTIPLES** are the times table answers

e.g. Multiples of 5 are:

5 10 15 20 25 .....

Multiples of 4 are:

4 8 12 16 20 .....

The Lowest Common Multiple of 5 and 4 is: 20

## 6/5 Order of operations

**B**racket

**I**ndices

**D**ivide } Do these in the order they appear

**M**ultiply

**A**dd } Do these in the order they appear

**S**ubtract

e.g. 3 + 4 x 6 - 5 = 22

first

(2 + 1) x 3 = 9

first

## 6/6 Addition

- Line up the digits in the correct columns

e.g. 48p + £2.84 + £9

```
     0 . 4 8
     2 . 8 4
     9 . 0 0+
   £1 2 . 3 2
     1 1   1
```

## 6/6 Subtraction

- Line up the digits in the correct columns

e.g. 645 - 427

```
H  T  U
6 ³4 ¹5
4  2  7  -
2  1  8
```

## 6/7 Equivalent fractions

- To simplify a fraction

  Example: $\frac{27}{36}$

First find the highest common factor of the numerator and denominator – which is 9, then divide

$$\frac{27^{\div 9}}{36_{\div 9}} = \frac{3}{4}$$

- To change fractions to the same denominator

  Example: $\frac{3}{4}$ and $\frac{2}{3}$

Find the highest common multiple of the denominators – which is 12, then multiply:

$$\frac{3^{x3}}{4_{x3}} = \frac{9}{12} \text{ and } \frac{2^{x4}}{3_{x4}} = \frac{8}{12}$$

## 6/8 Add & subtract fractions

- Make the denominators the same

| | |
|---|---|
| e.g. $\frac{1}{5} + \frac{7}{10}$<br>$= \frac{2}{10} + \frac{7}{10}$<br>$= \frac{9}{10}$ | e.g. $\frac{4}{5} - \frac{2}{3}$<br>$= \frac{12}{15} - \frac{10}{15}$<br>$= \frac{2}{15}$ |

Do not add denominators

## 6/9 Multiply fractions

- Write 5 as $\frac{5}{1}$
- Multiply numerators & denominators

| | |
|---|---|
| e.g. $5 \times \frac{2}{3}$<br>$= \frac{5}{1} \times \frac{2}{3}$<br>$= \frac{10}{3} = 3\frac{1}{3}$ | e.g. $\frac{4}{5} \times \frac{2}{3}$<br>$= \frac{8}{15}$ |

## 6/9 Divide fractions

- Write 5 as $\frac{5}{1}$
- Invert the fraction after ÷ sign
- Multiply numerators & denominators

| | |
|---|---|
| e.g. $\frac{2}{3} \div 5$<br>$= \frac{3}{2} \times \frac{1}{5}$<br>$= \frac{3}{10}$ | e.g. $\frac{4}{5} \div \frac{2}{3}$<br>$= \frac{4}{5} \times \frac{3}{2}$<br>$= \frac{12}{10} = 1\frac{2}{10} = 1\frac{1}{5}$ |

## 6/10 Multiply/divide decimals by 10, 100

| thousands | hundreds | tens | units | • | tenths | hundredths | thousandths |
|---|---|---|---|---|---|---|---|
| 4 | 3 | 5 | 2 | • | 6 | 1 | 7 |

- **To multiply by 10,** move each digit one place to the left

e.g. 35.6 x 10 = 356

| Hundreds | Tens | Units | • | tenths |
|---|---|---|---|---|
| | 3 | 5 | • | 6 |
| 3 | 5 | 6 | • | |

- **To divide by 10,** move each digit one place to the right

e.g. 35.6 ÷ 10 = 356= 3.56

| Tens | Units | • | tenths | hundredths |
|---|---|---|---|---|
| 3 | 5 | • | 6 | |
| | 3 | • | 5 | 6 |

- **To multiply by 100,** move each digit 2 places to the left
- **To divide by 100,** move each digit 2 places to the right

**AN ALTERNATE METHOD**

Instead of moving the digits
Move the decimal point the opposite way

## 6/11 Multiply decimals

Step 1 – remove the decimal point
Step 2 – multiply the two numbers
Step 3 – Put the decimal back in

Example: 0.06 x 8
=> 6 x 8
=> 48
=> 0.48

## 6/11 Divide decimals

Use the bus shelter method
Keep the decimal point in the same place
Add zeros for remainders

Example: 6.28 ÷ 5

```
    1 . 2 5 6
5 ) 6 . 12 28 30
```

## 6/12 Fraction, decimal, percentage equivalents

**LEARN THESE:**

| |
|---|
| $\frac{1}{4}$ = 0.25 = 25% |
| $\frac{1}{2}$ = 0.5 = 50% |
| $\frac{3}{4}$ = 0.75 = 75% |
| $\frac{1}{10}$ = 0.1 = 10% |

- **Percentage to decimal to fraction**

27% = 0.27 = $\frac{27}{100}$

7% = 0.07 = $\frac{7}{100}$

70% = 0.7 = $\frac{70}{100}$ = $\frac{7}{10}$

- **Decimal to percentage to fraction**

0.3 = 30% = $\frac{3}{10}$

0.03 = 3% = $\frac{3}{100}$

0.39 = 39% = $\frac{39}{100}$

- **Fraction to decimal to percentage**

$\frac{4}{5}$ = $\frac{80}{100}$ = 80% = 0.8

*Change to 100*

$\frac{3}{8}$ = 3 ÷ 8 = 0.375 = 37.5%

$$\begin{array}{r} 0.375 \\ 8\overline{)3.^{3}0^{6}0^{4}0} \end{array}$$

$\frac{9}{12}$ = $\frac{3}{4}$ = 0.75 = 75%

Cancel by 3

## 6/13 Fraction of quantity

- $\frac{4}{5}$ means ÷ 5 x 4

e.g. To find $\frac{4}{5}$ of £40

£40 ÷ 5 x 4 = £40

## 6/13 Percentage of quantity

Use only

- 50% - $\frac{1}{2}$
- 10% - $\frac{1}{10}$
- 1% - $\frac{1}{100}$

| |
|---|
| Example : To find 35% of £400<br>10% = £40<br>20% = £80<br>5% = £20<br>35% = £140 |

## 6/14 Similar shapes

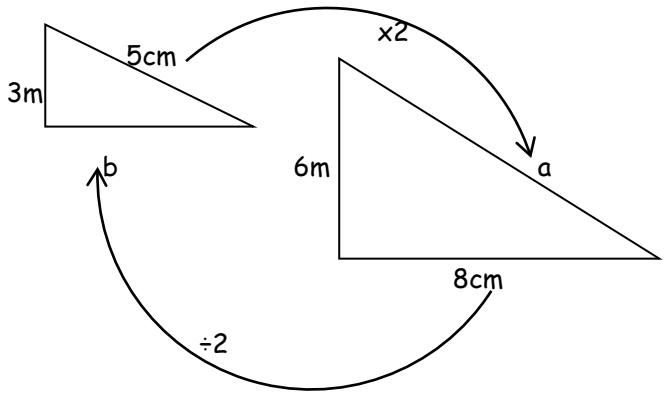

When a shape is enlarged by a scale factor the two shapes are called SIMILAR shapes

Scale factor = 6 ÷ 3 = 2
Length a = 5 x 2 = 10cm
Length b = 8 ÷ 2 = 4cm

## 6/14 Unequal sharing

**Example- unequal sharing of sweets**

| A gets | B gets |
|---|---|
| 3 shares | 4 shares |
| => 3 sweets | 4 sweets |
| => 12 sweets | 16 sweets |

x4 x4

## 6/15 Express missing numbers

**algebraically**

An unknown number is given a letter

Examples

2a – 4 = 8

2a = 12 so a = 6

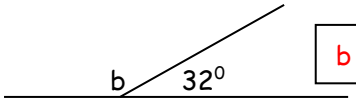


b + 32 = 180 so b = 148⁰

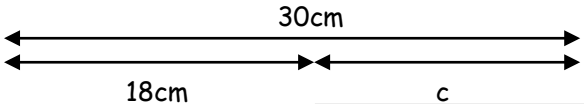


18 + c = 30 so c = 12

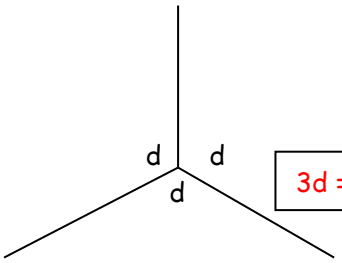


3d = 360⁰ so d = 120⁰

## 6/15 Use a word formula

Example: -Time to cook a turkey
Cook for 45min per kg weight
Then a further 45min

For a 6kg turkey, follow the formula:
45min x 6 + 45min
=270min + 45min
=315min
= 5h 15min

## 6/16 Number sequences

- **Understand position and term**

| Position | 1 | 2 | 3 | 4 |
|---|---|---|---|---|
| Term | 3 | 7 | 11 | 15 |

+4

Term to term rule = +4
Position to term rule is x 4 - 1
*(because position 1 x 4 – 1 = 3)*
nth term = n x 4 -1 = 4n - 1

- **Generate terms of a sequence**

If the nth term is 5n + 1
1st term *(n=1)* = 5x1 + 1 = 6
2nd term *(n=2)* = 5x2 + 1= 11
3rd term *(n=3)* = 5x3 + 1 = 16

## 6/17 Possible solutions of a number sentence

Example: x and y are numbers
Rule: x + y = 5
Possible solutions: x = 0 and y = 5
x = 1 and y = 4
x = 2 and y = 3
x = 3 and y = 2
x = 4 and y = 1
x = 5 and y = 0

## 6/18 Convert units of measure

**METRIC**

When converting measurements follow these rules:

- When converting from a **larger unit to a smaller** unit we **multiply** (x)
- When converting from a **smaller unit to a larger** unit we **divide** (÷)

UNITS of LENGTH
10mm = 1cm
100cm = 1m
1000m = 1km

UNITS of MASS
1000g = 1kg
1000kg = 1tonne

UNITS of VOLUME
1000ml = 1 litre
100cl = 1litre

UNITS of TIME
60sec = 1 min
60min = 1 hour
24h = 1 day
365days = 1 year

## 6/19 Convert units of measure

**METRIC/IMPERIAL**

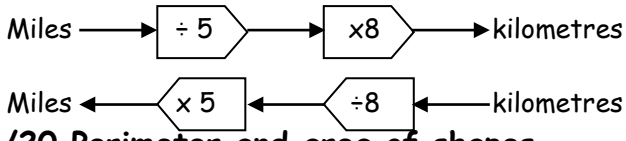

LEARN: 5 miles = 8km

## 6/20 Perimeter and area of shapes

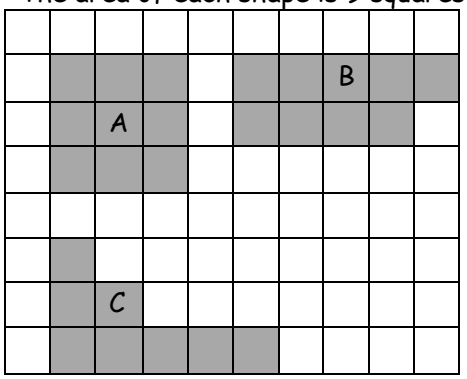

Shapes can have the SAME area but different perimeters

The area of each shape is 9 squares

Perimeter of each shape is different
A – 12; B – 14; C -16

## 6/21 Area of parallelogram & triangle

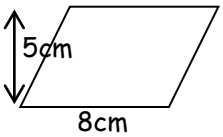

- **Area of parallelogram**

Area of parallelogram = b x h
= 8 x 5
= 40cm$^2$

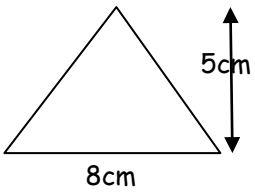

- **Area of triangle ($\frac{1}{2}$ a parallelogram)**

Area of triangle = $\frac{b \times h}{2}$
= $\frac{8 \times 5}{2}$
20cm$^2$

## 6/22 Volume

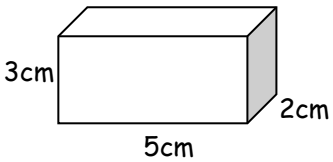

- **Volume of cuboid**

Volume = l x w x h
= 5 x 3 x 2
= 30cm$^3$

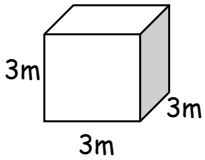

- **Volume of cube**

Volume = l x w x h
= 3 x 3 x 3
= 27m$^3$

## 6/23 Construct 2D shapes

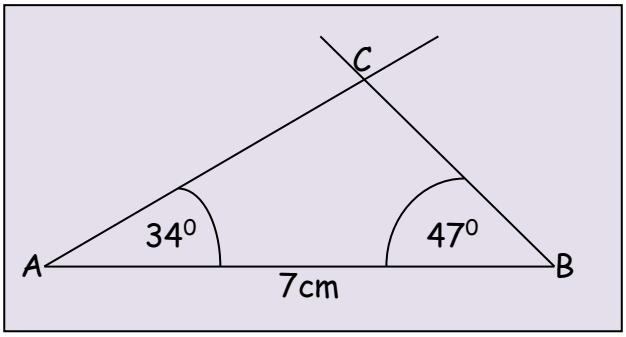

Example : Triangle with side and angles given

- Draw line AB = 7cm
- Draw angle 34$^0$ at point A from line AB
- Draw angle 47$^0$ at point B from line AB
- Extend to intersect the lines at C

## 6/23 Construct 3D shapes

CUBE & its net

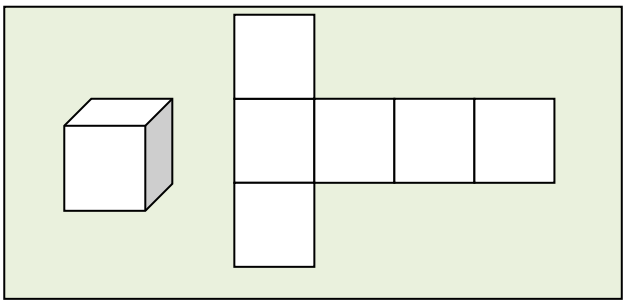

CUBOID & its net

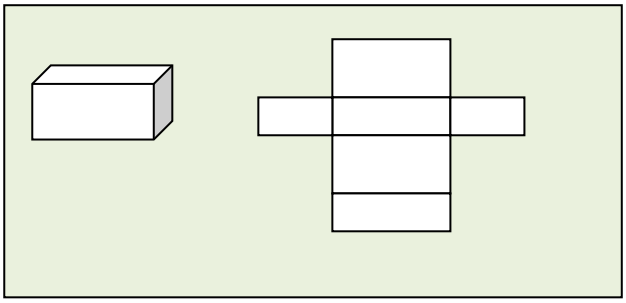

TRIANGULAR PRISM & its net

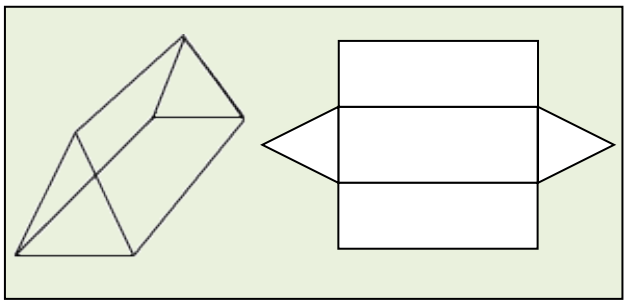

## 6/24 Properties of shapes

## TRIANGLES – sum of angles = $180^0$

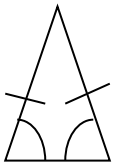

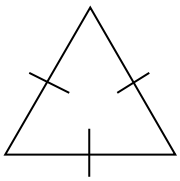

ISOSCELES triangle
2 equal sides & 2 equal angles

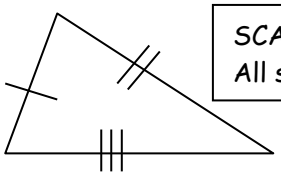

EQUILATERAL triangle
3 equal sides & ALL angles $60^0$

SCALENE triangle
All sides & angles different

## QUADRILATERALS – sum of angles = $360^0$

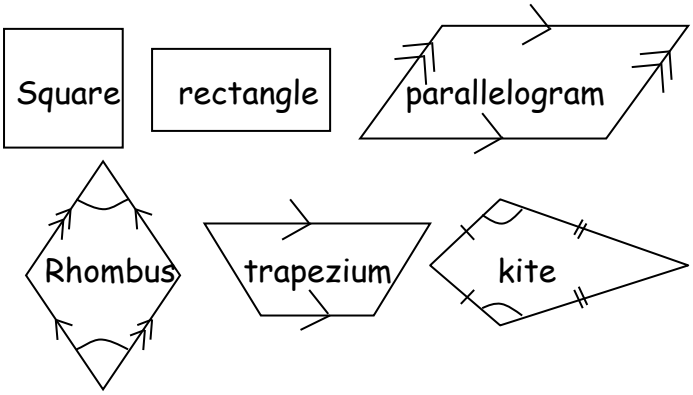


## REGULAR POLGONS – all sides the same

- Polygons have straight sides
- Polygons are named by the number sides

  3 sides – triangle
  4 sides – quadrilateral
  5 sides – pentagon
  6 sides – hexagon
  7 sides – heptagon
  8 sides – octagon
  9 sides – nonagon
  10 sides – decagon

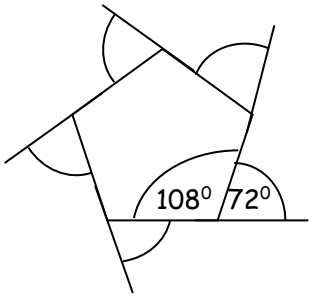

- Sum of exterior angles is always $360^0$

- interior & exterior angle add up to $180^0$

- the interior angles add up to:

Triangle $=1 \times 180^0 = 180^0$
Quadrilateral $=2 \times 180^0 = 360^0$
Pentagon $=3 \times 180^0 = 540^0$
Hexagon $=4 \times 180^0 = 720^0$ etc

## 6/25 Parts of a circle

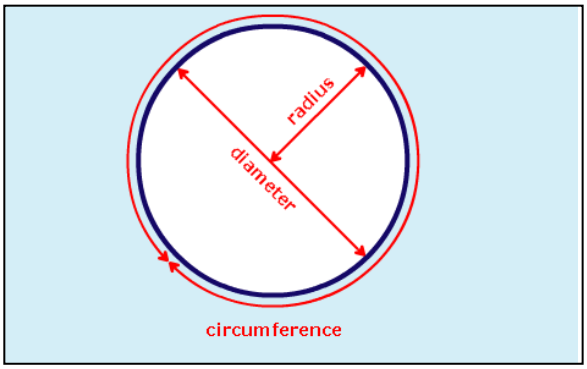

- The circumference is the distance all the way around a circle.
- The diameter is the distance right across the middle of the circle, passing through the centre.
- The radius is the distance halfway across the circle.
- The radius is always half the length of the diameter. ($d = 2 \times r$) or ($r = \frac{1}{2} \times d$)

## 6/26 Angles and straight lines

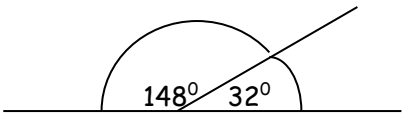

- Angles on a straight line add up to $180^0$

$$148^0 + 32^0 = 180^0$$

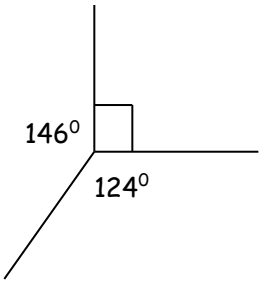

- Angles about a point add up to $360^0$

$$146^0 + 90^0 + 124^0 = 360^0$$

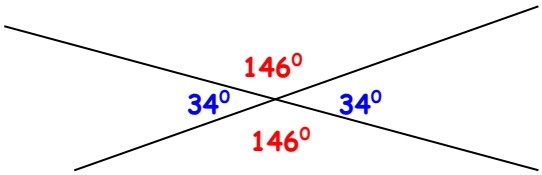

- Vertically opposite angles are equal

## 6/27 Position on a co-ordinate grid

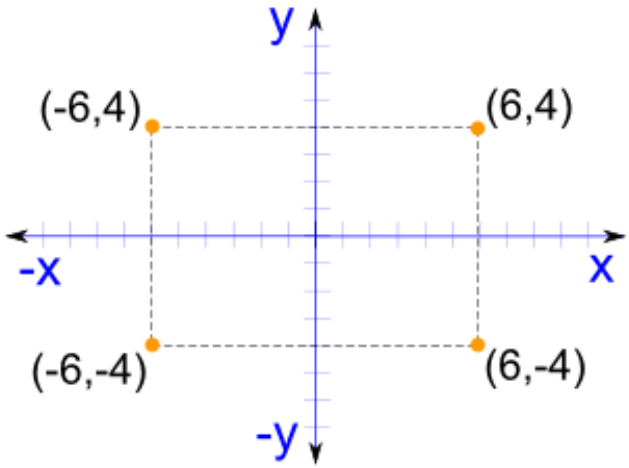


## 6/28 Transformations

- **Translation** - A shape moved along a line

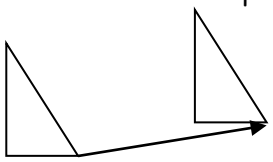

Example – Move shape A 3 right & 4 down

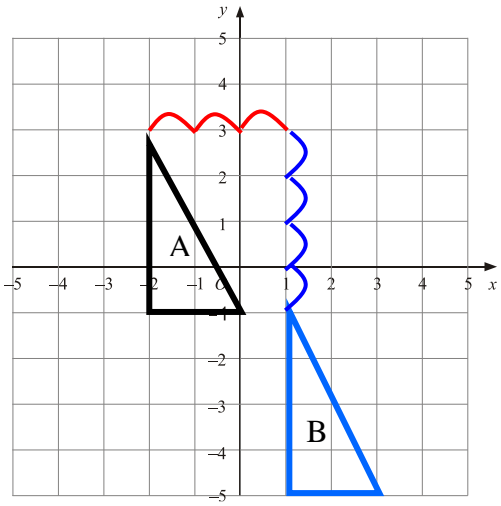

Can also be written as a vector $\begin{pmatrix} 3 \\ -4 \end{pmatrix}$ Right Down

Notice:

- The new shape stays the same way up
- The new shape is the same size

- **Reflect a shape in x-axis**

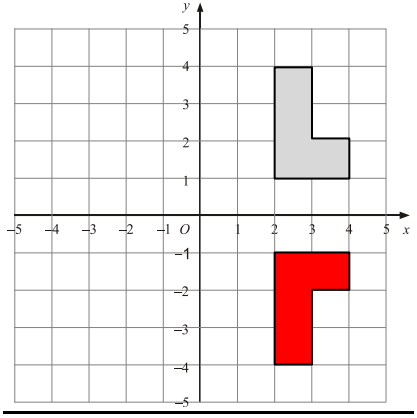

- **Reflect a shape in y-axis**

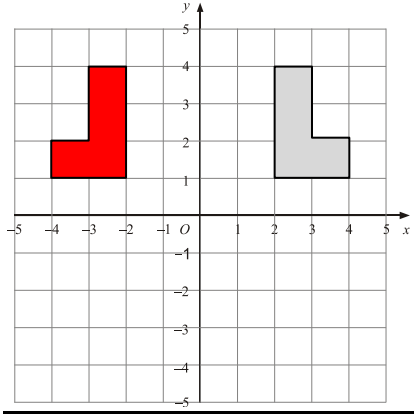

## 6/29 Graphs

## Pie chart

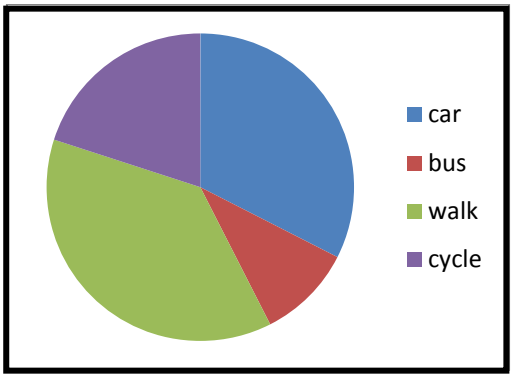

| Transport | Frequency | Angle |
|---|---|---|
| Car | 13 | 13 x 9=117$^0$ |
| Bus | 4 | 4 x 9=36$^0$ |
| Walk | 15 | 15 x 9=135 |
| Cycle | 8 | 8 x 9=72 |

Total frequency = 40

360$^0$ ÷ 40 = 9$^0$ per person

## Line graph

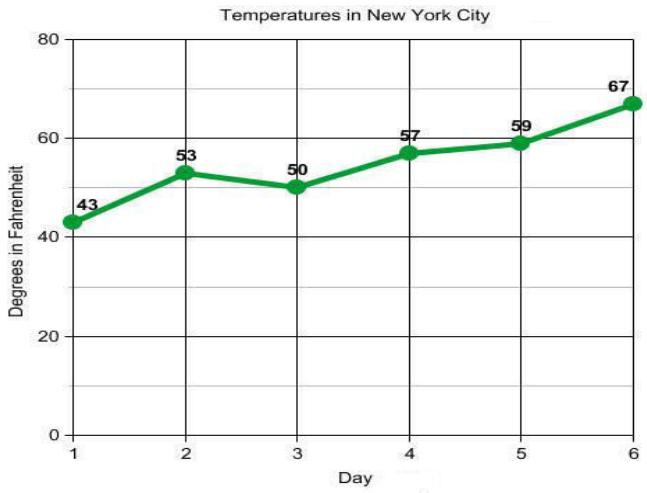

Line graphs show changes in a single variable – in this graph changes in temperature can be observed.

## 6/30 The mean

The mean is usually known as the average.
The mean is not a value from the original list.
It is a typical value of a set of data

**Mean = total of measures ÷ no. of measures**

e.

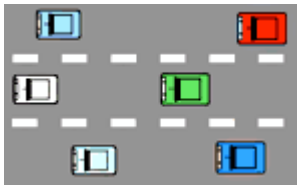

g.- Find mean speed of 6 cars travelling on a road

Car 1 – 66mph
Car 2 – 57mph
Car 3 – 71mph
Car 4 – 54mph
Car 5 – 69mph
Car 6 – 58mph

$$\text{Mean} = \frac{66+57+71+54+69+58}{6}$$

$$= \frac{375}{6}$$

= 62.5mph

Mean average speed was 62.5mph